PRE-
PRIMARY 1

HOMEWORK ACTIVITY

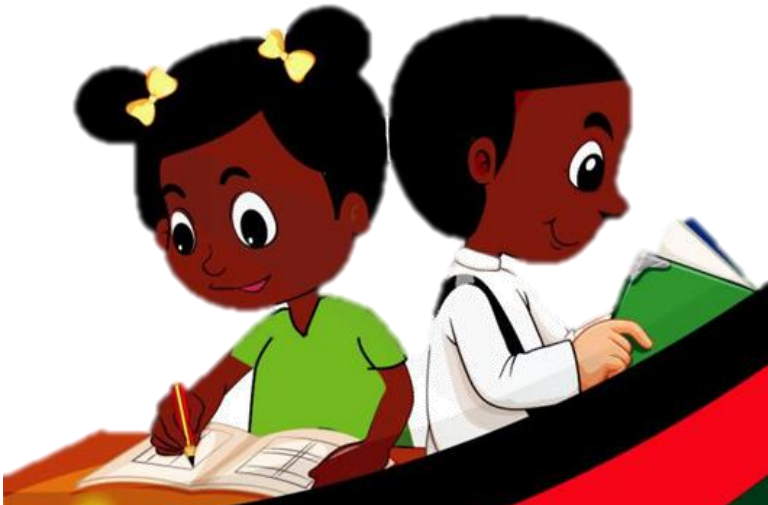

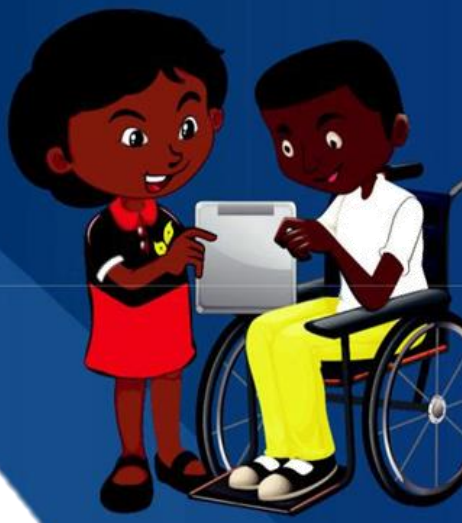

NAME:_____

RELIGIOUS ACTIVITY

1.

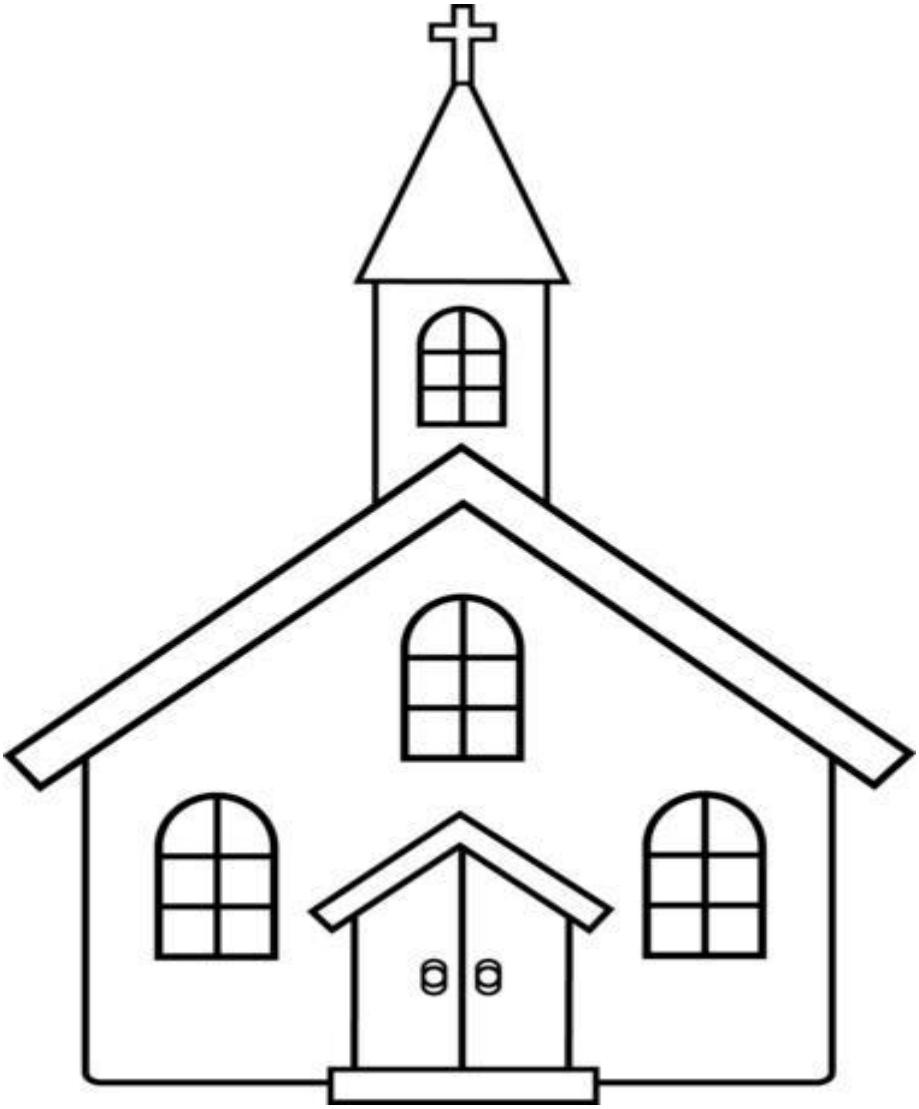

Colour the church as a place of worship

2. Name some of the things that we do in church

3.

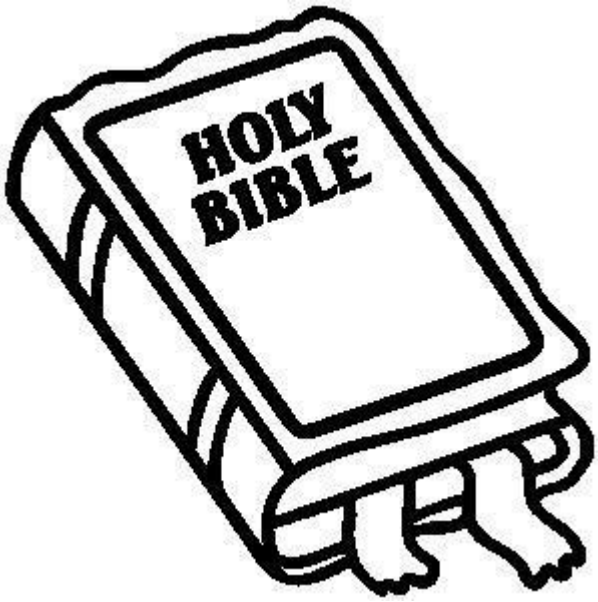

Recognise and colour the bible

4.

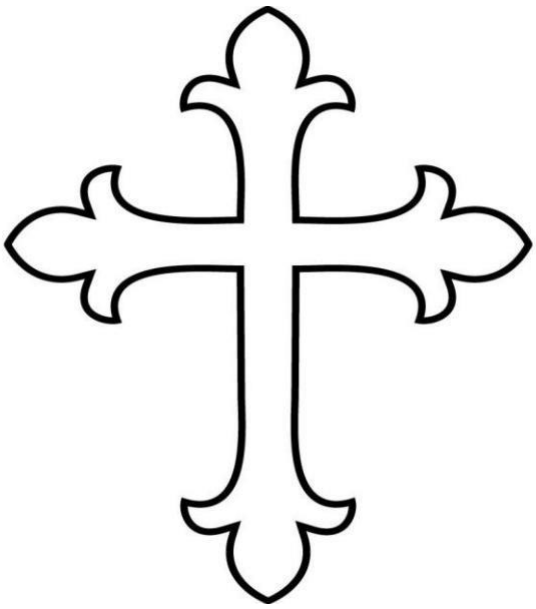

Recognise and colour the cross

LANGUAGE ACTIVITY

1. Recognise the sounds

d b e h z y u r n m p

t o s v a j w i c x

k l f g

2. Fill in the missing sounds

a ..... c ..... e ..... g ..... i ..... k ..... m

..... o ..... q ..... s ..... u ..... w ..... y .....

3. Re-write the ‘a’ blends

a ba ca da fa ga ha ja

__ ____ ____ _____ _____ _____ _____ _____

ka la ma na pa ra sa ta

___ ___ ____ _____ ____ _____ _____ _____

va wa ya za

___ _____ _____ _____

4. Read the two letter words

at	us	in
am	as	an
is	or	up
on	it	he
of	if	ox

MATHEMATICS ACTIVITY

1.

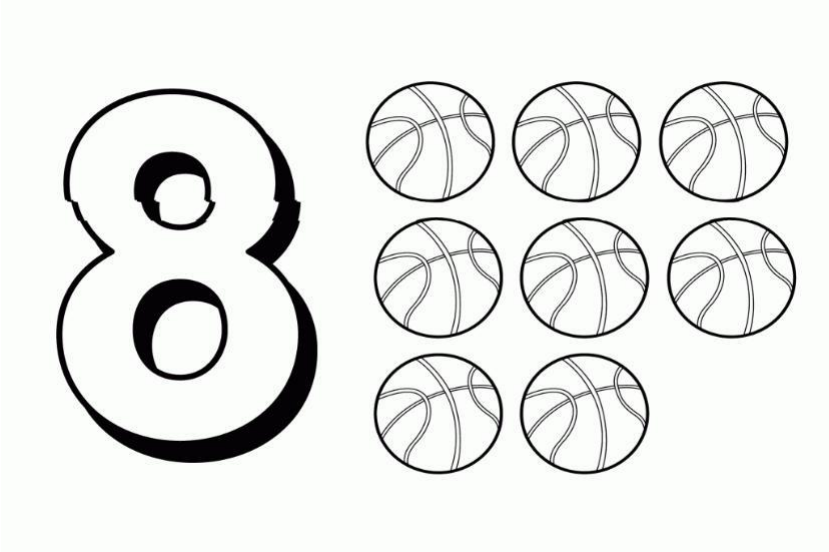

Recognise the number and colour

2.

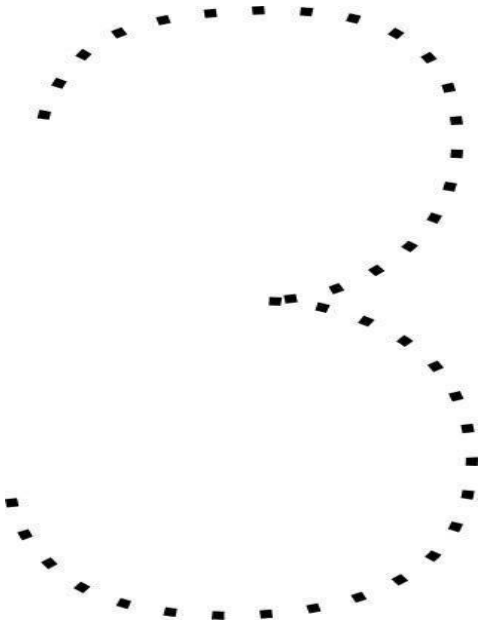

Join the dots

3.

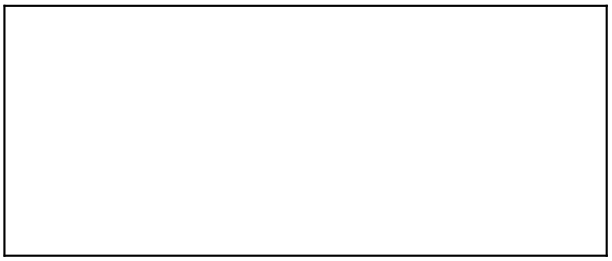

Colour the rectangle

4. Write numbers 1 – 10

_____ _____ _____ _____ _____

_____ _____ _____ _____ _____

5. Draw balls

6 _____ 8 _____

3 _____ 4 _____

5 _____ 2 _____

LANGUAGE

1.

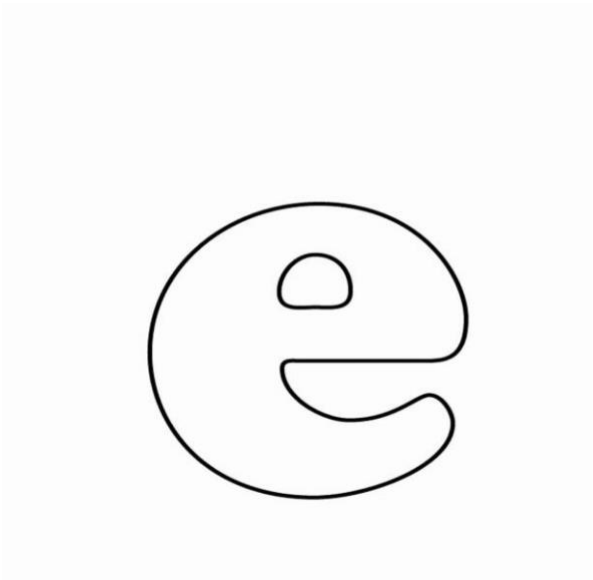

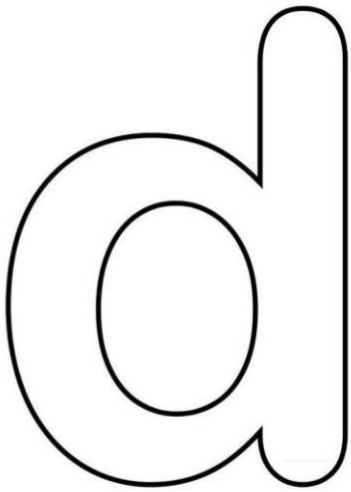

Recognise and colour

2.

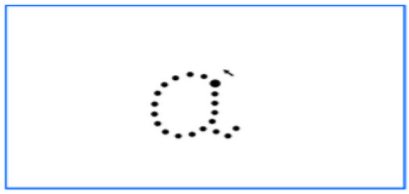

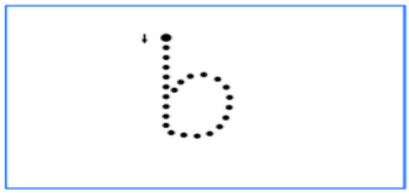

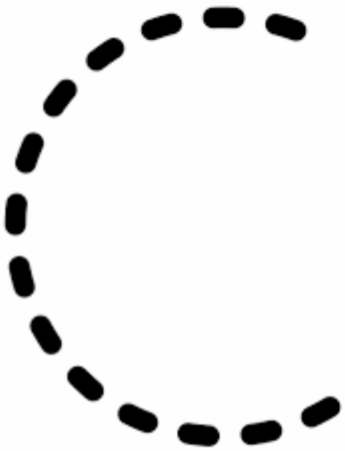

Join the dots

3. Match the pictures

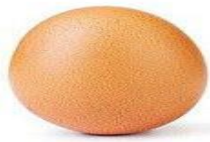

pot

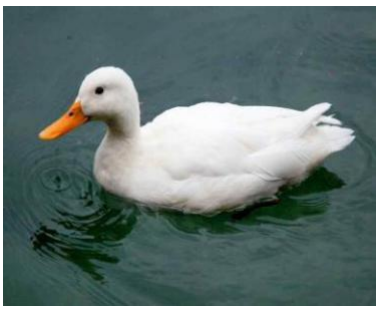

cat

apple

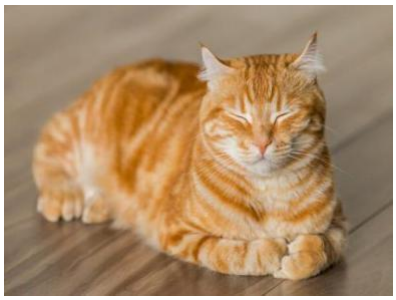

egg

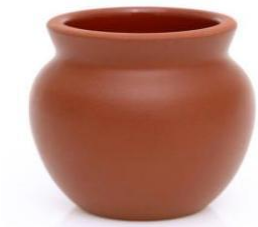

duck

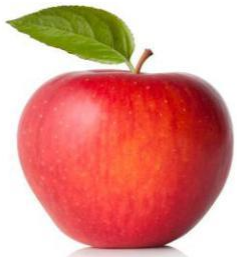

ENVIRONMENTAL ACTIVITY

1.Name 6 wild animals

2. Name parts of the body

3. Draw 2 domestic animals

cat

hen

CREATIVE ACTIVITY

1. Colour the giraffe

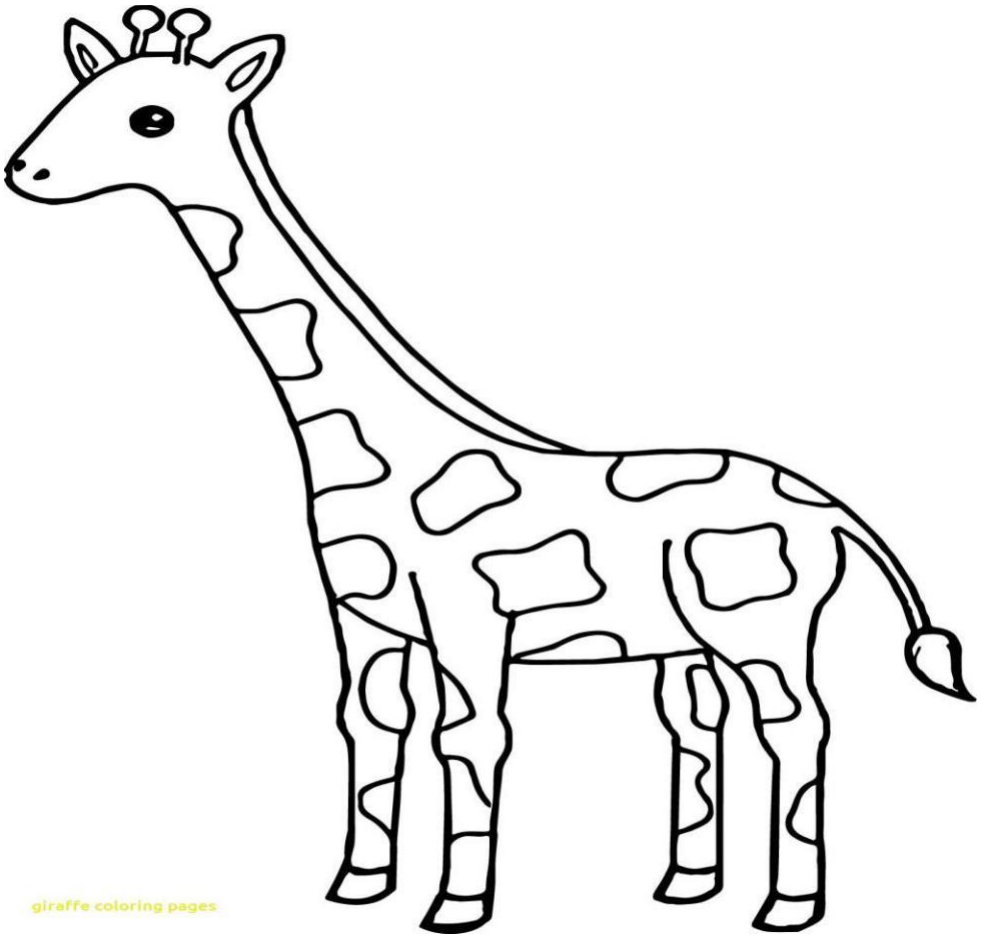

How many are they?

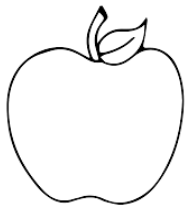

_____ apple

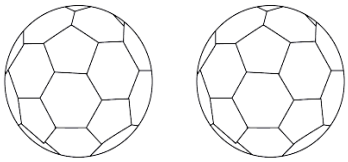

_____ balls

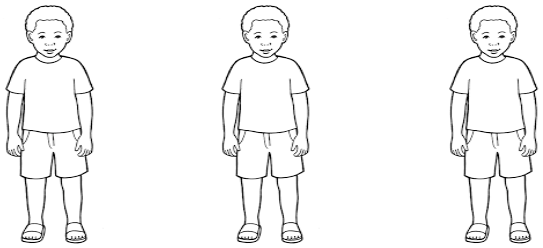

_____ boys

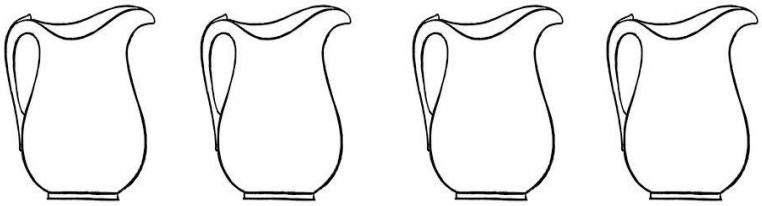

_____ jugs

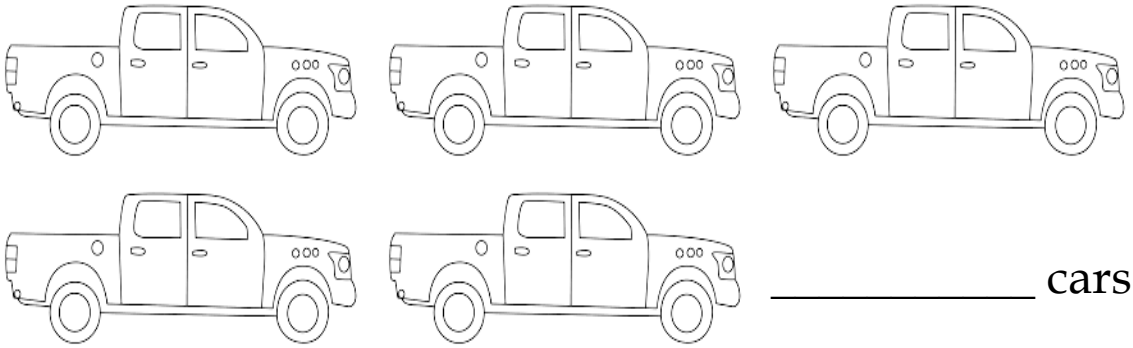

_____ cars

Write numbers 1 – 20 in the boxes;

1									**10**
11									**20**

Colour the shapes below;

Red colour

blue colour

Green colour

yellow colour

Brown colour

Add the sums

3 + 1 = _____ 2 + 2 = _____

1 + 1 = _____ 4 + 2 = _____

Draw balls to show the number value

Example: 3 = 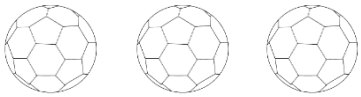

5 = _____

7 = _____

2 = _____

4 = _____

10 = _____

3 = _____

Which one is smaller? [show by ticking]

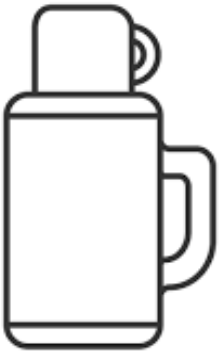

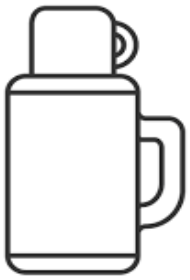

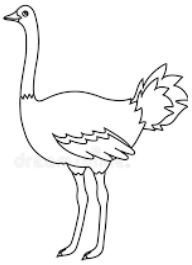

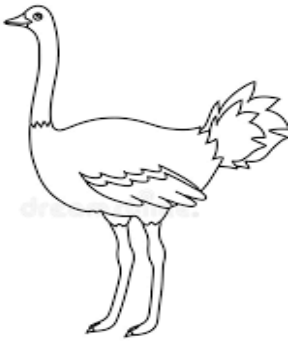

Circle the correct numbers

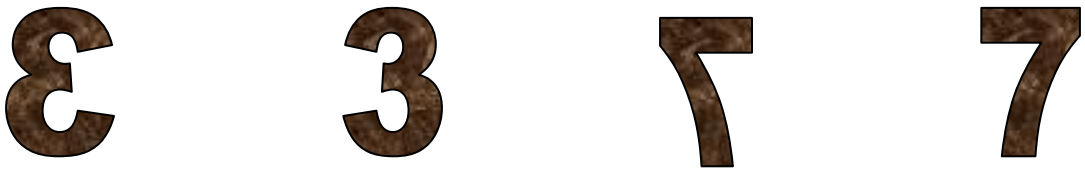

Match the same value

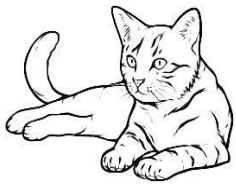

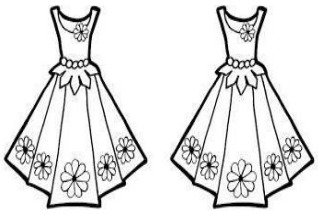

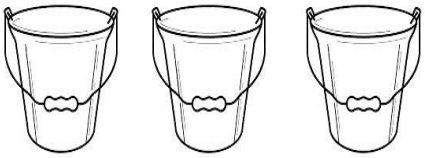

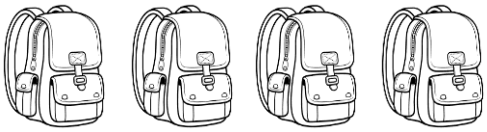

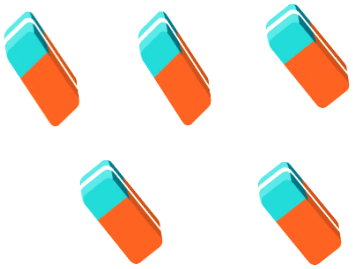

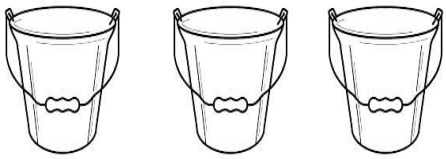

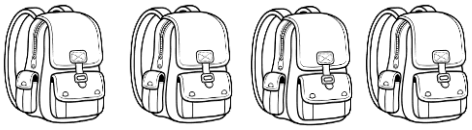

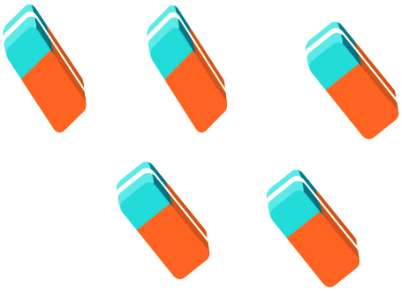

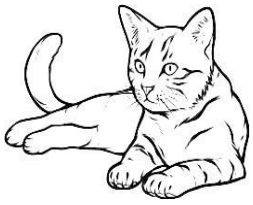

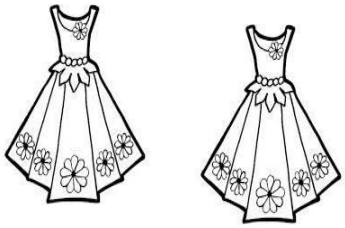

LANGUAGE ACTIVITIES

Fill in with sound **- e –**

b ___ ll

t ___ ll

f ____ ll

b ___ d

v___ st

p ___ n

Re-write again

Example: bed <u>bed</u>

hen _____

hut _____

boy _____

cup _____

men _____

What are they? [name by matching]

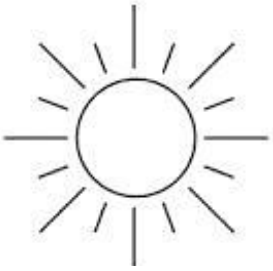

Vest

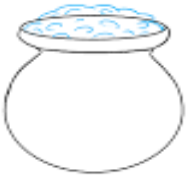

Tree

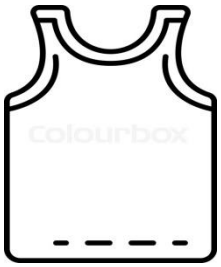

Van

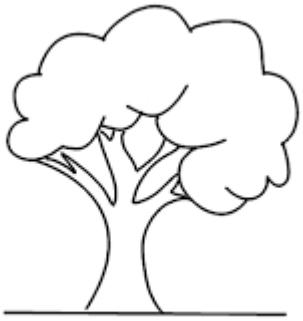

Sun

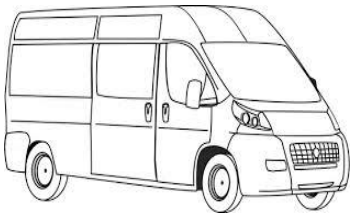

pot

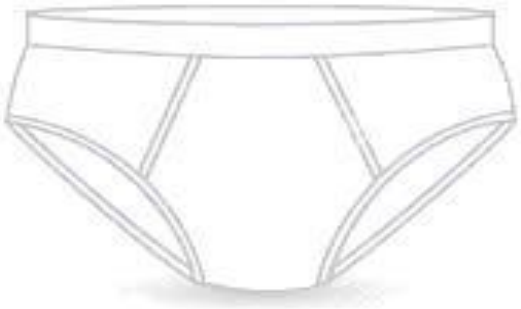

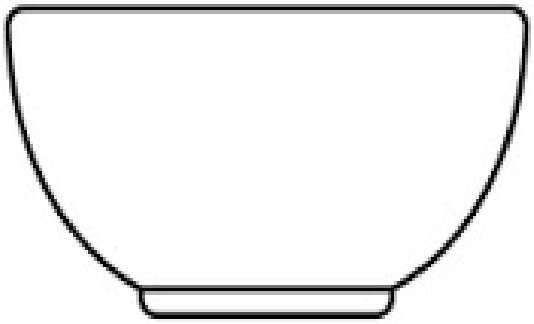

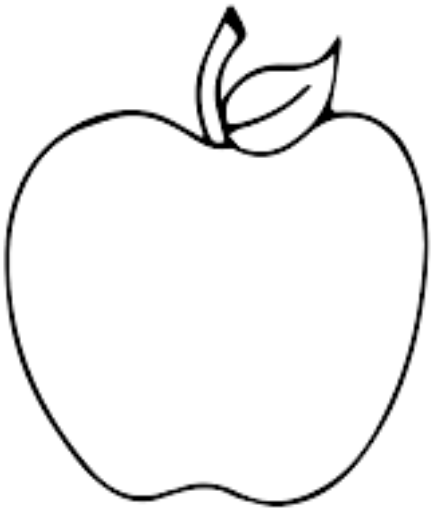

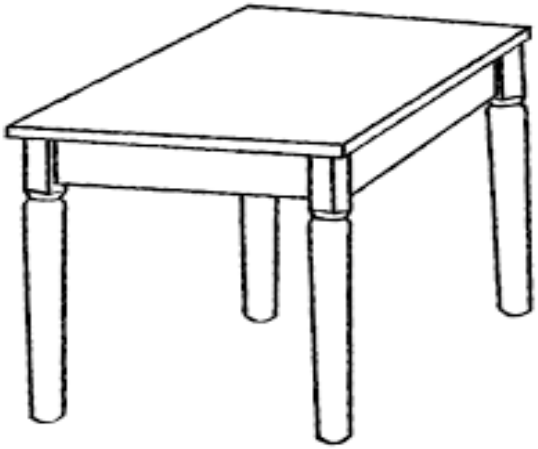

Colour these pictures

Complete the sounds

O bo _____ do _____ go

e be _____ _____ fe _____

Make words with these sounds;

Example: b = bed

C = _____

d = _____

t = _____

h = _____

f = _____

Complete these sentences

Tom has a _____

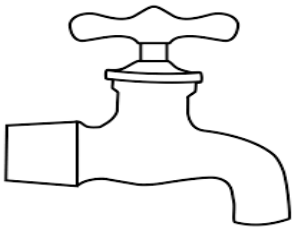

This is a big _____

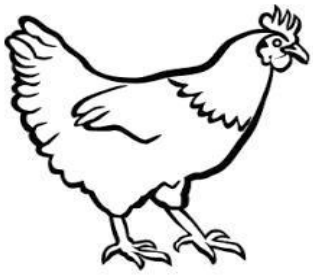

Look at a _____

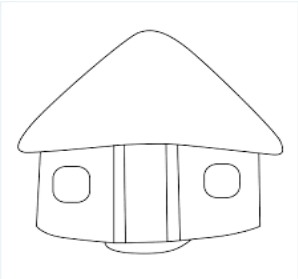

A _____ is bad.

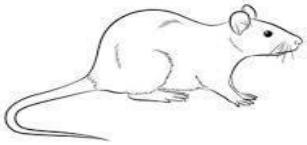

This is a _____

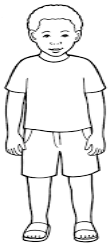

rat boy hut hen tap

ENVIRONMENTAL ACTIVITIES

This is my _____ 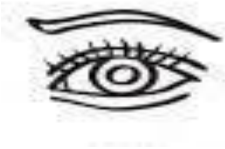

I have two _____ 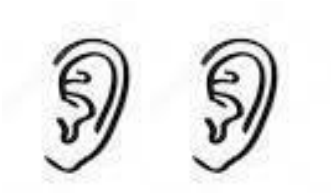

I have one _____ 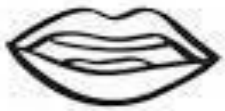

This is my _____ 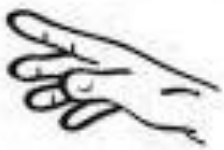

My _____ are two 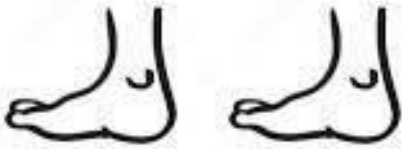

My _____ is big. 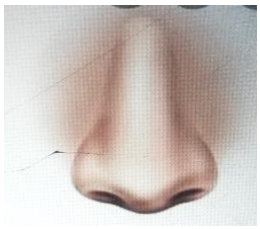

Legs **nose** **hand** **ear** **mouth** **eye**

What are they called? [match]

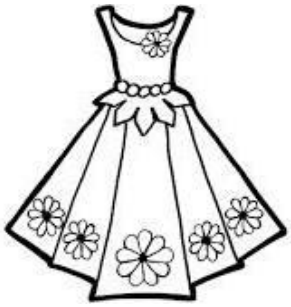

belt

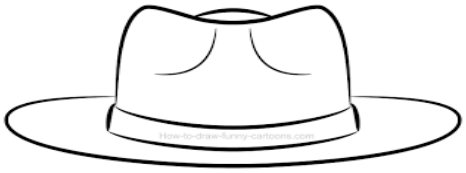

Socks

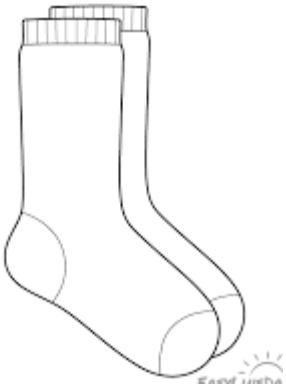

dress

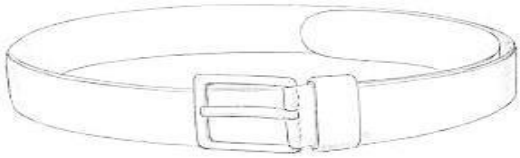

skirt

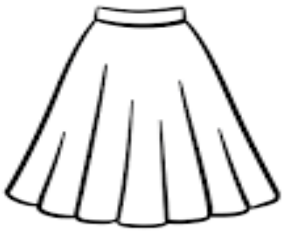

hat

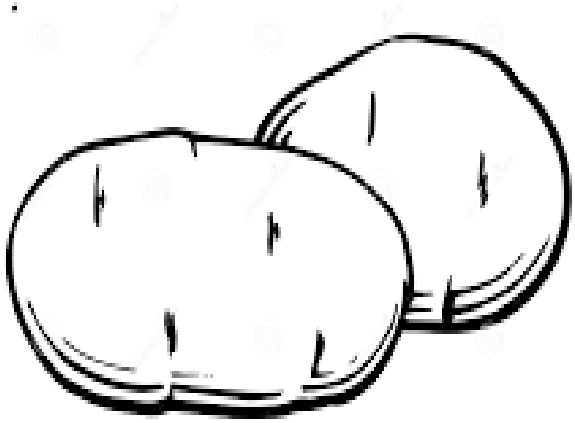

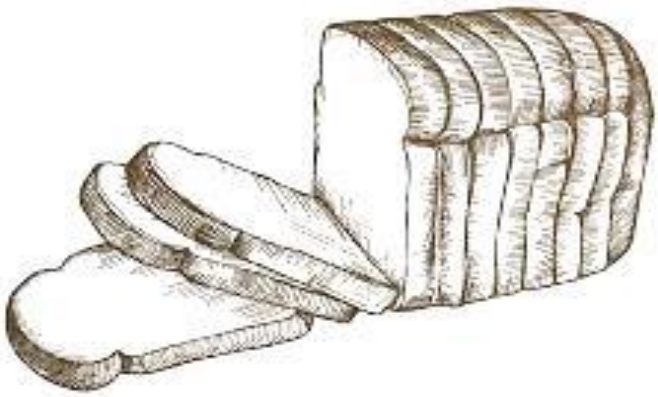

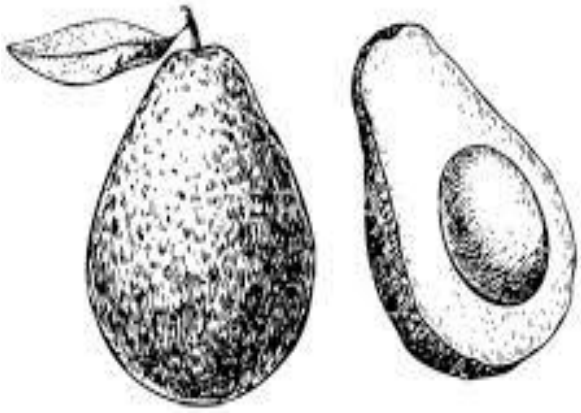

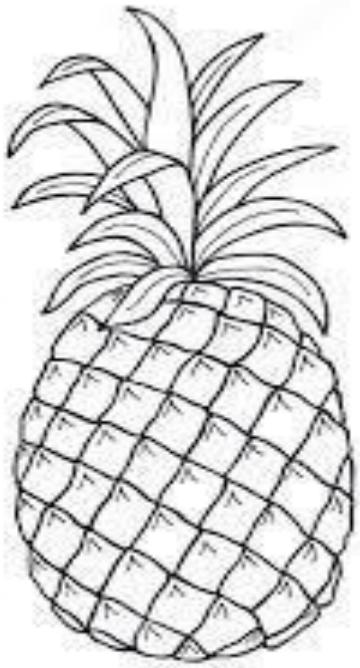

Colour our foods

What is the weather?

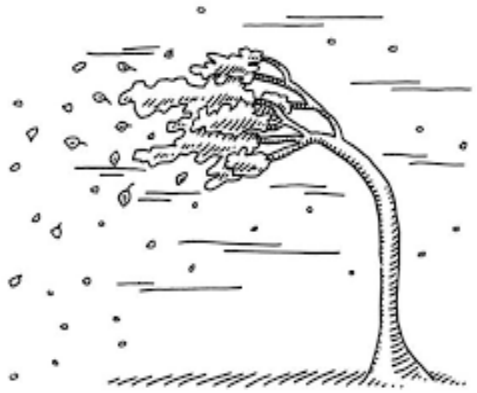

_____

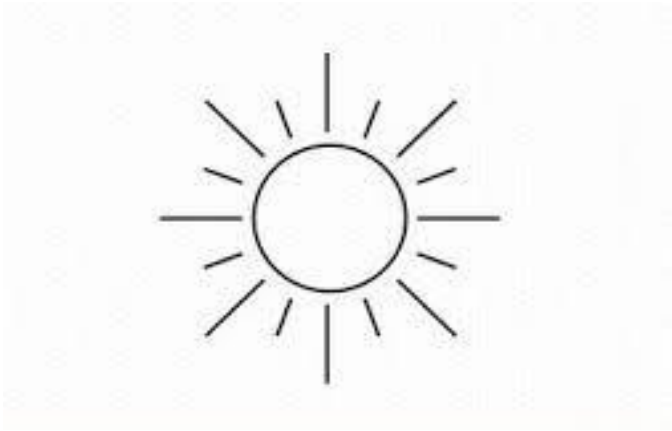

_____

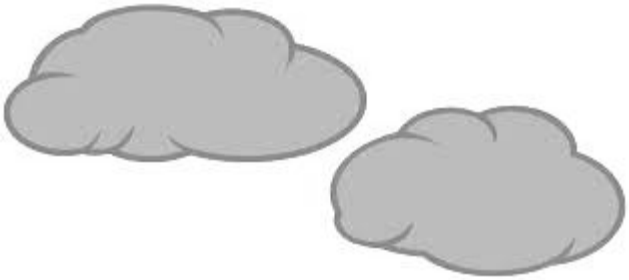

_____

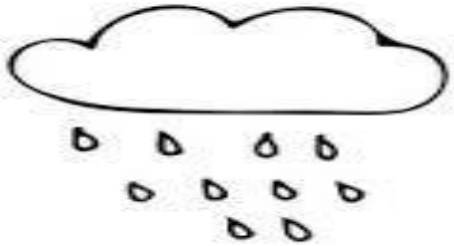

_____

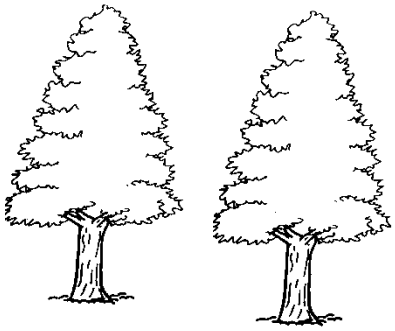

_____

Calm sunny windy cloudy rainy

RELIGIOUS ACTIVITIES

God made _____

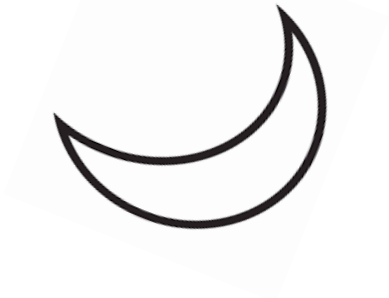

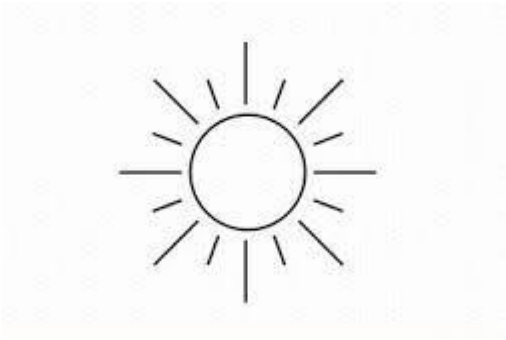

_____ gives us light

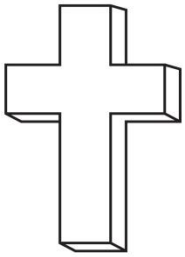

This is a _____

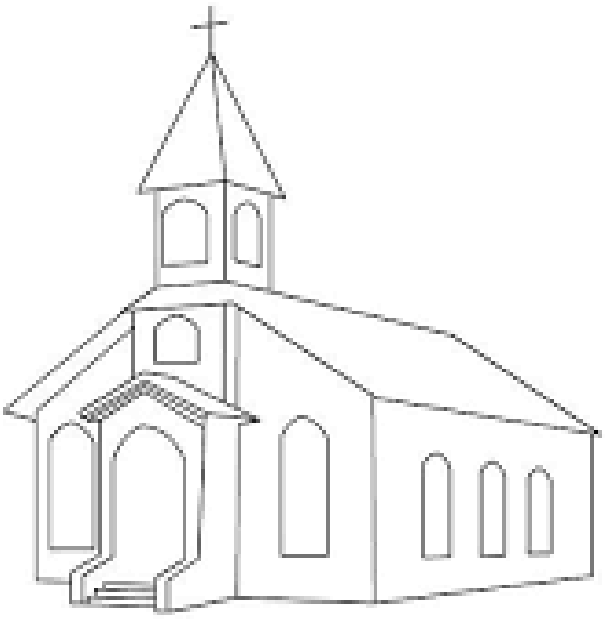

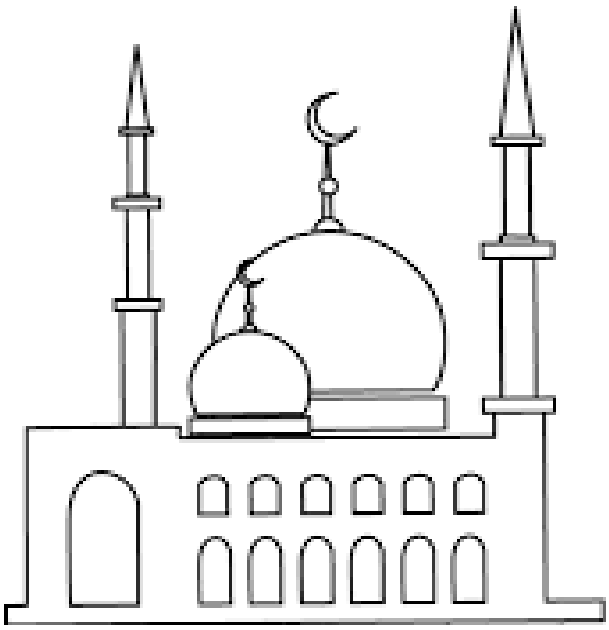

Colour the church and the mosque

Draw the following creations of God

A fish a bird a man

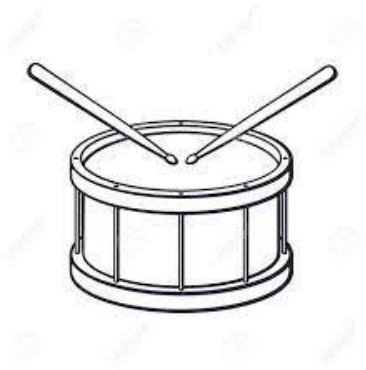

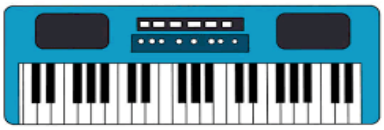

We play a _____

We use a keyboard to _____

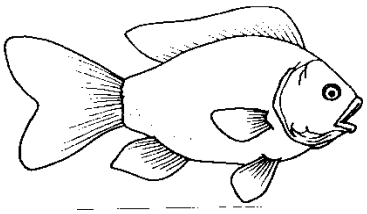

God created a _____

drum **fish** **sing**

CREATIVE ACTIVITIES

Colour the pictures below;

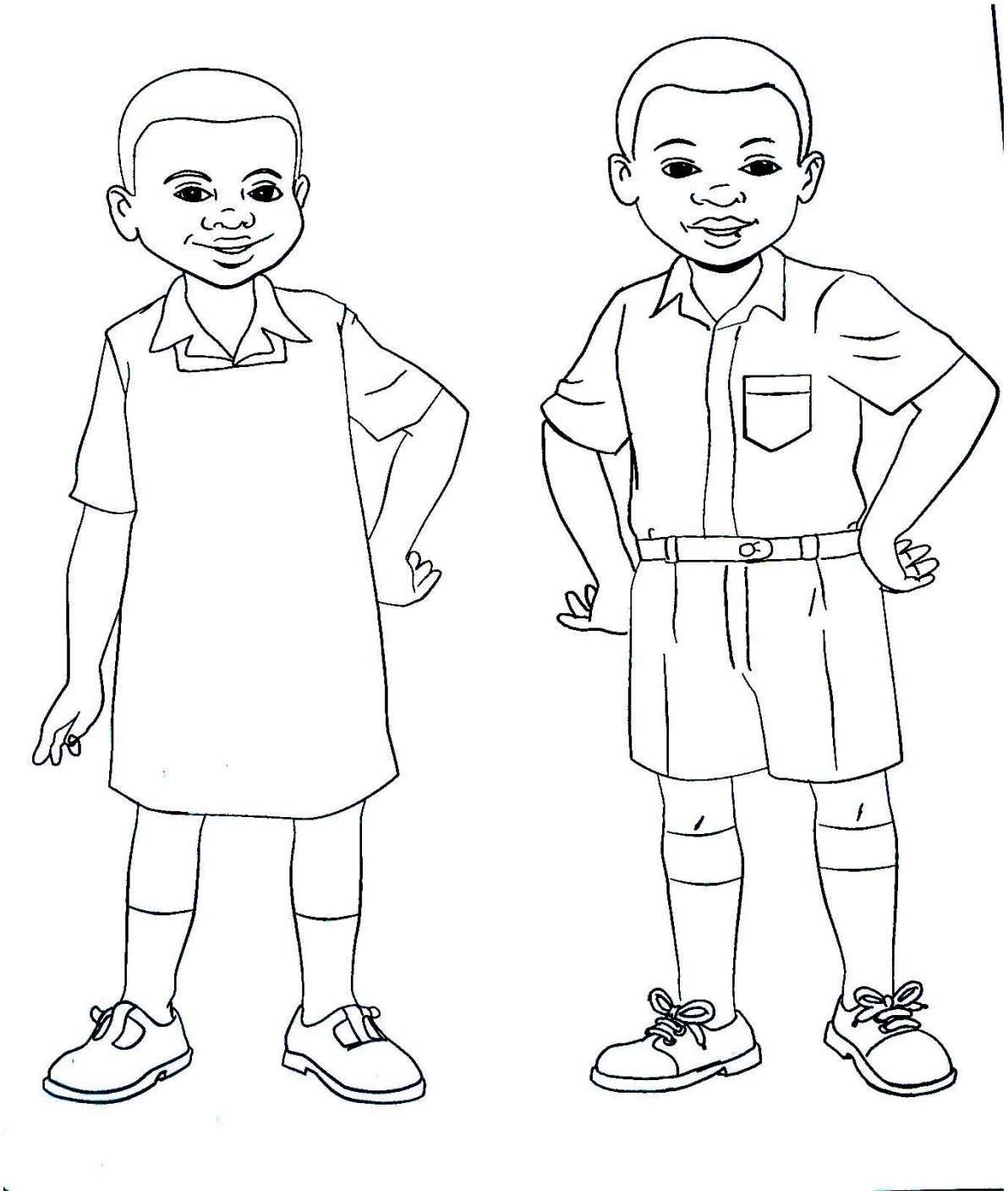

Complete the patterns

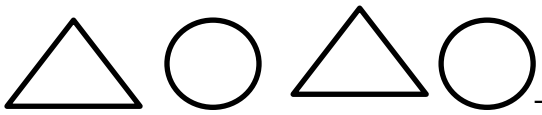

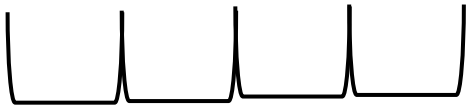

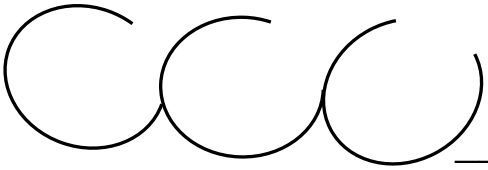

Colour our flag

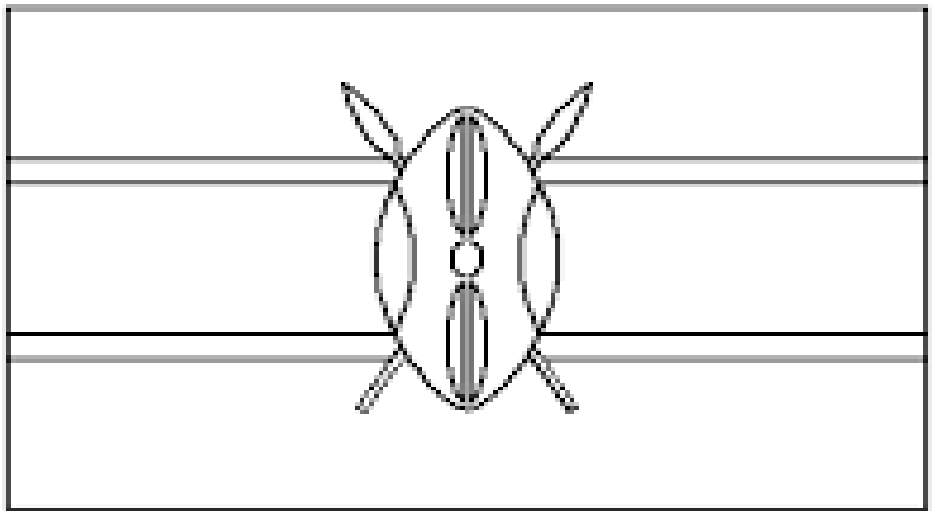

Black

Red

Green

MATHEMATIC ACTIVITIES PART 2

1. Fill in the missing numbers:

1 ___, ____, ____, 5, 6, ____, _____ 9, 10

____, _____, _____ , _____, ____, 16, 17, 18, ____, ____

2. Put together

1 + 2 = _____ 2 + 2 = _____

3 + 1 = _____ 1 + 1 = _____

3 + 3 = _____ 3 + 4 = _____

3. Which numbers come before;

_____, 3

_____, 6

_____ , 9

4. Match the numbers with the value

2 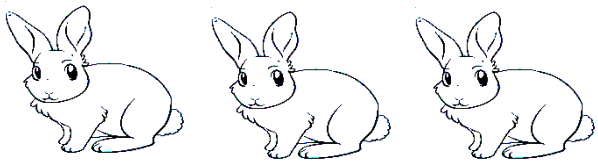

4 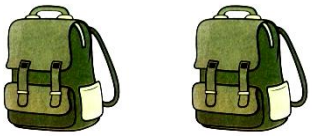

1 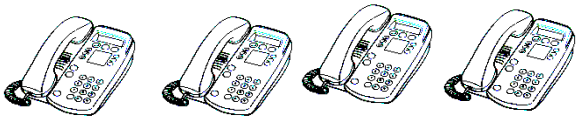

3 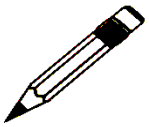

5. Put together

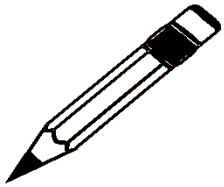 + 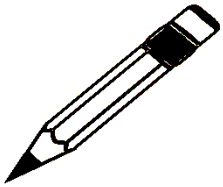 = _____

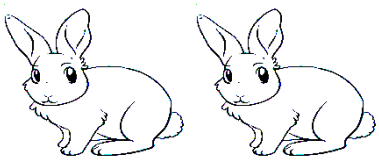 + 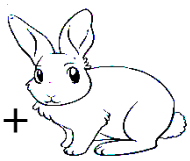 =_____

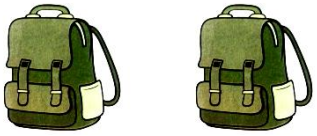 + 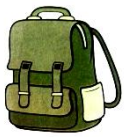 =_____

LANGUAGE ACTIVITIES

1. **Fill in with** **a e i o u**

T __y	g __ t	b ___ y
S __ n	f __ n	c __ w
T __ t	p __ n	h __ d

2. **Make word with sounds given by adding ‘n’ at the end**:

Example; Ma = man

Su: _____

fa: _____

Pe: _____

Fi: _____

Gu: _____

Pa: _____

This is a 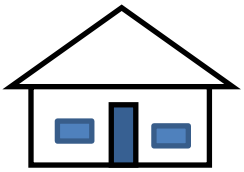 _____

I have a 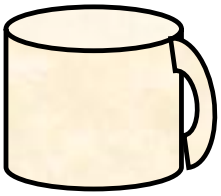 _____

My father has an 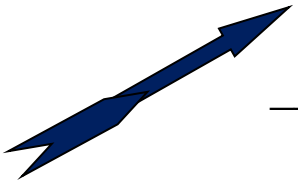 _____

I like eating 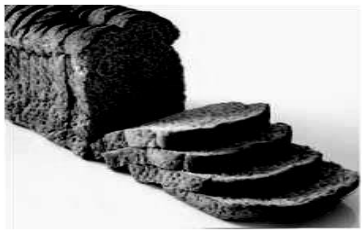 _____

It is a beautiful 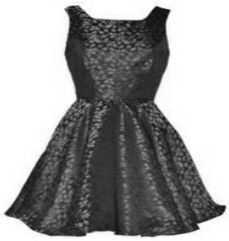 _____

arrow
house
cup
bread
dress

3. Re-write these words well

oyb _____

upc _____

cta _____

acr _____

4. Draw the following objects

Car

ball

5. Complete the sentences below

My name is _____

I am _____ years old

I am a_____ (**boy, girl, man, woman**)

I am in pre-primary _____ (**one, two**)

I go to _____ to learn (**market, school**)